Q1. (a)
Which numbers are represented by these tally marks?

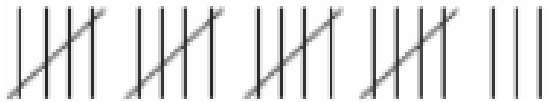

☐

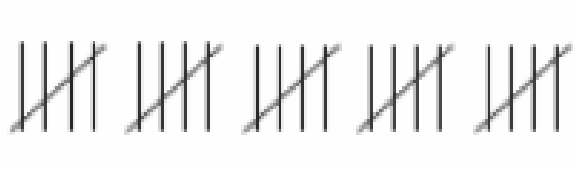

☐

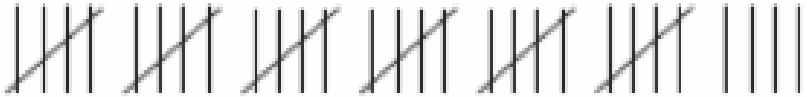

☐

Q1. (b)
Represent these numbers using tally marks.

11 _____

14 _____

29 _____

Q.2

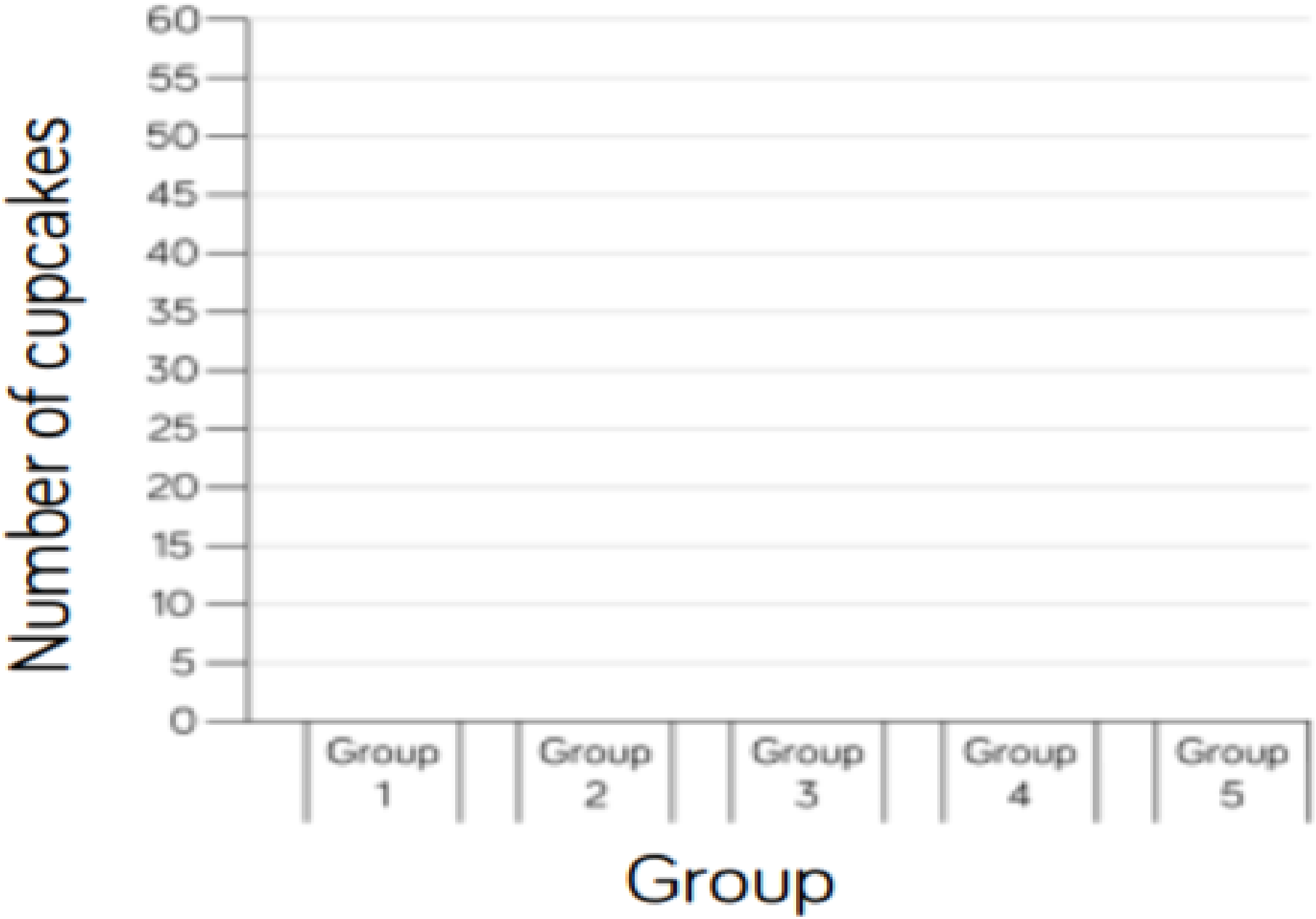

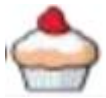

Use the information from the pictogram to complete the bar chart.

= 5 cupcakes

Group	Number of cupcakes eaten
1	
2	
3	
4	
5	

Bonus Q! How many cakes were sold altogether?

_____

Q.3

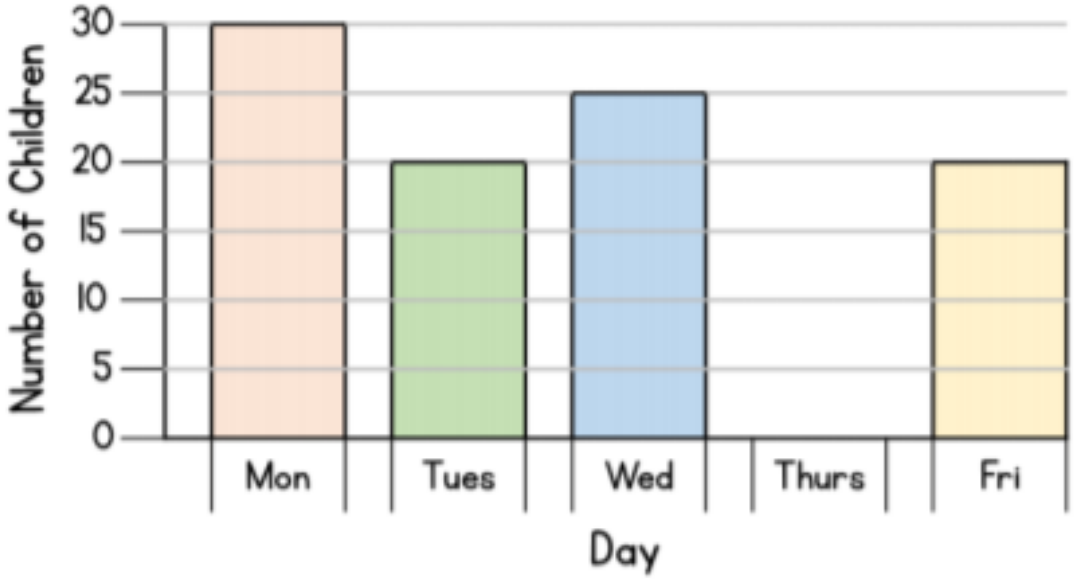

Use the information from the bar and tally chart to answer these questions.

The table and bar chart show how many children attend breakfast club each day.

Day	Number of Children
Monday	30
Tuesday	
Wednesday	25
Thursday	15
Friday	

Complete the table and bar chart.

How many more children attend on Monday than on Friday?

_____

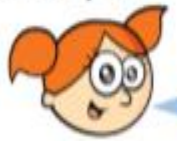

Alex says,

Less than 100 people go to breakfast club each week.

Do you agree? Explain your answer.

EXT 1:

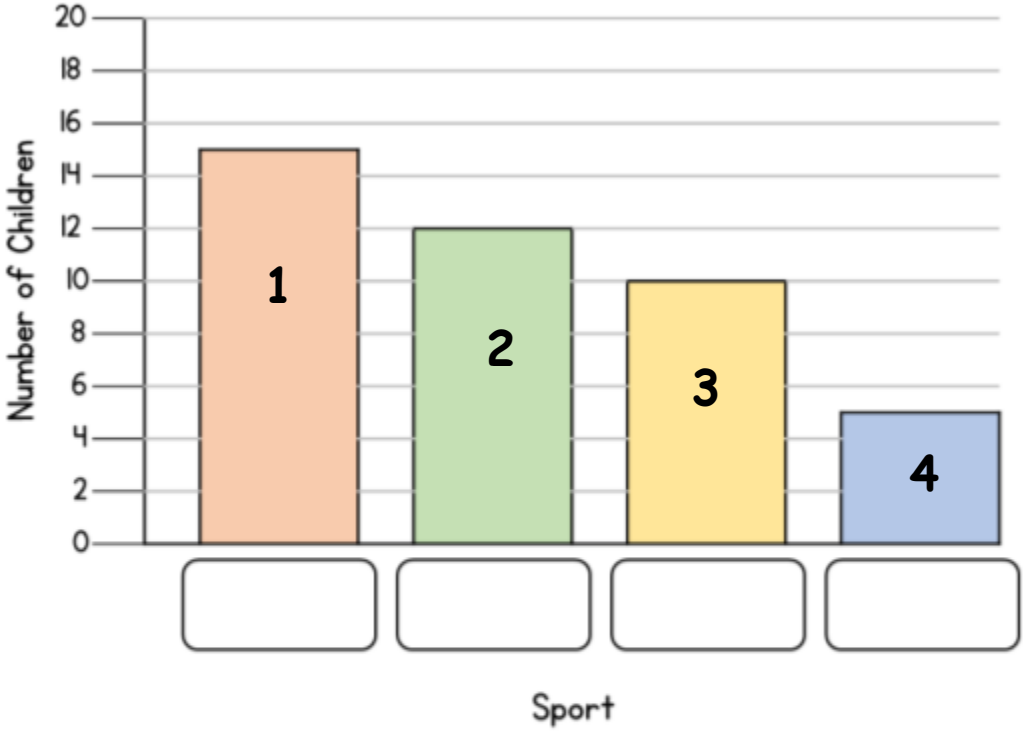

Use the information to complete the missing labels on the bar chart.

1 =_____

2 =_____

3 =_____

4 =_____

Netball is the most popular sport.

Three times as many people like netball as like rugby.

Twice as many people like tennis as like rugby.

The number of people who like football is more than 10

EXT 2: Diagnostic Questions – Bar charts

Let’s mark our work!

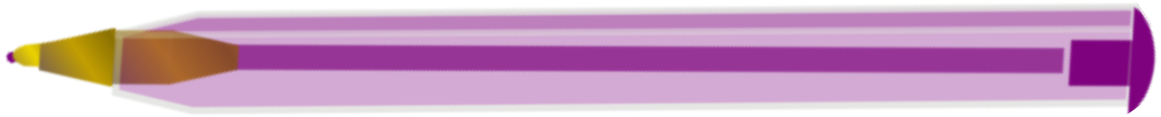

Q1. (a)
Which numbers are represented by these tally marks?

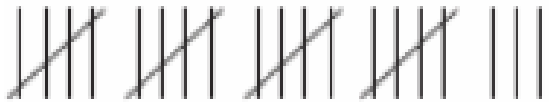

23

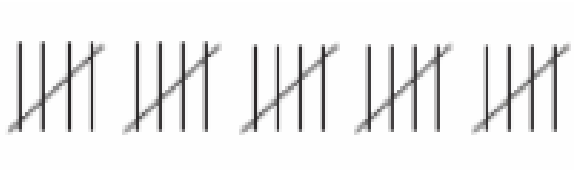

25

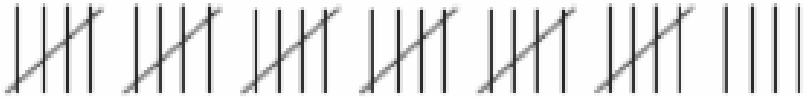

34

Q1. (b)
Represent these numbers using tally marks.

11 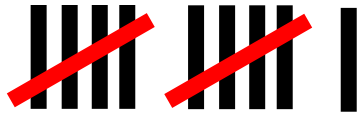

14 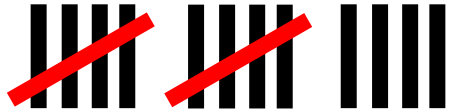

29 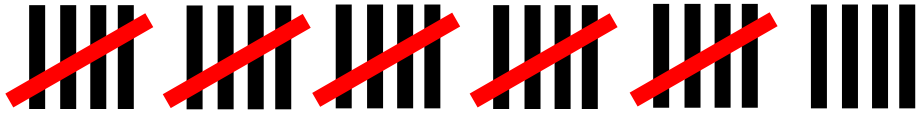

Q.2

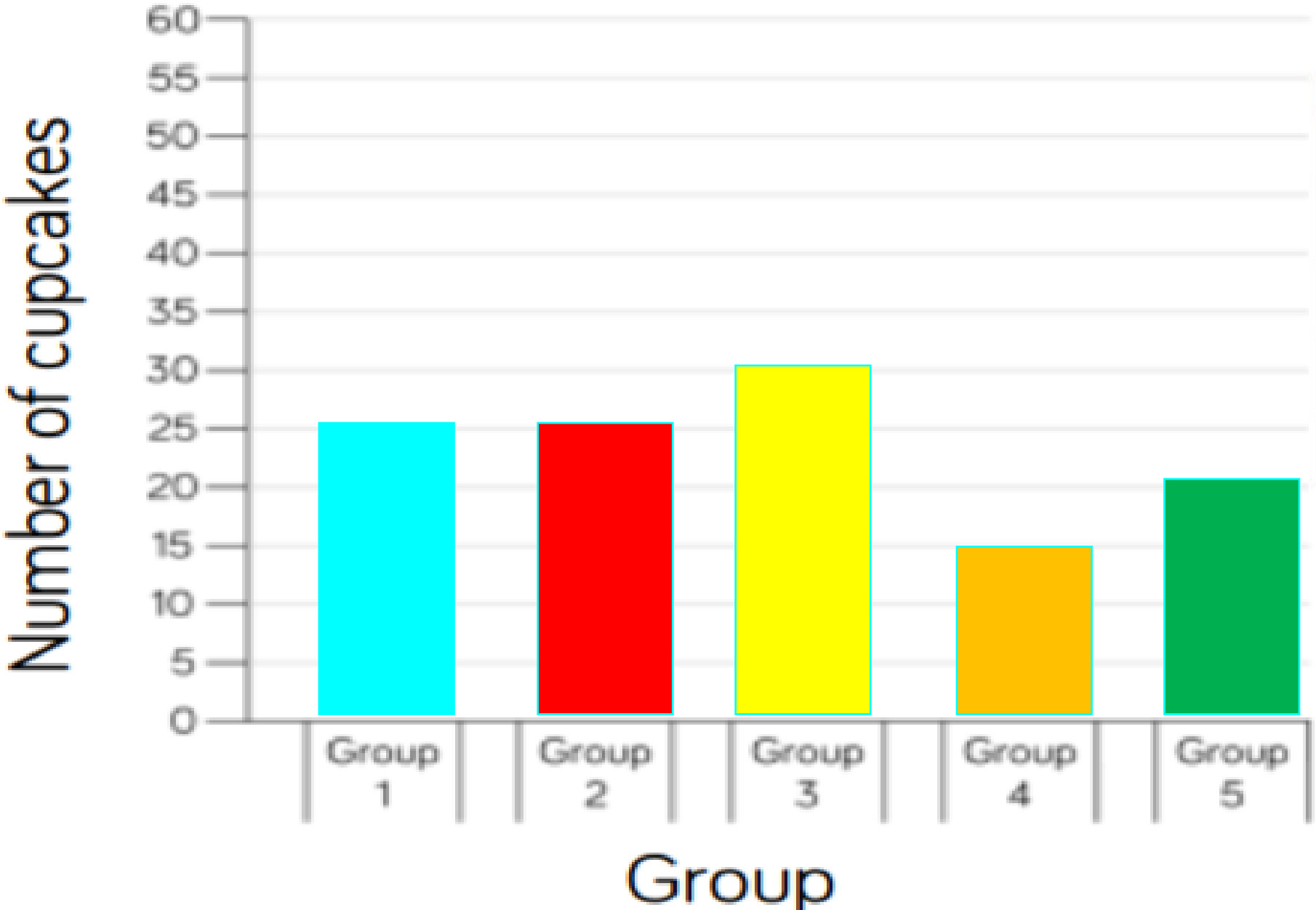

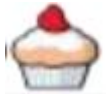

Use the information from the pictogram to complete the bar chart.

= 5 cupcakes

Group	Number of cupcakes eaten
1	
2	
3	
4	
5	

Bonus Q! How many cakes were sold altogether?

23 x 5 = 115

(20 x 5) + (3 x 5)

100 + 15 = 115

Q.3

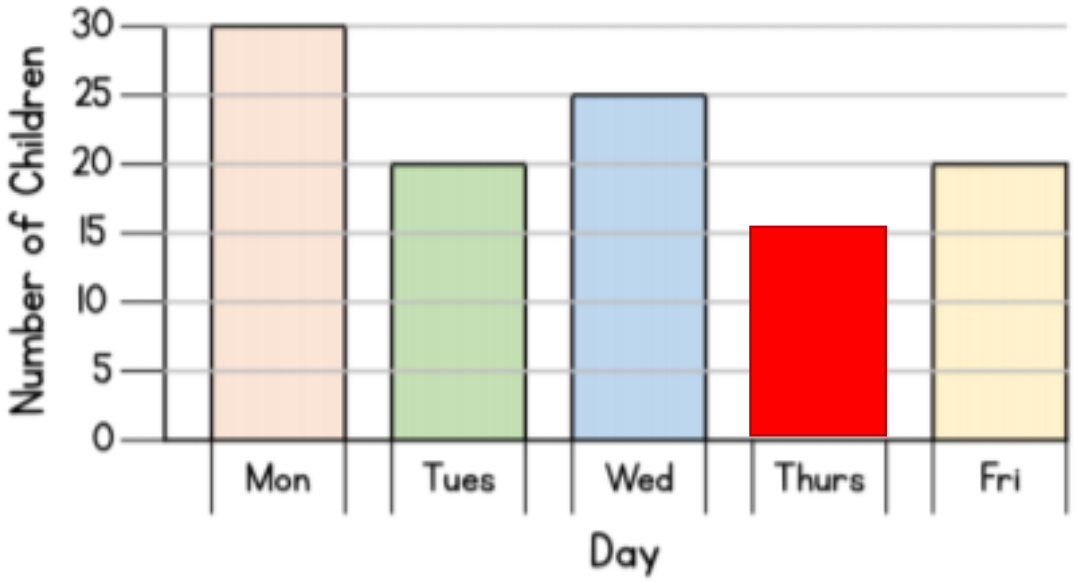

Use the information from the bar and tally chart to answer these questions.

The table and bar chart show how many children attend breakfast club each day.

Day	Number of Children
Monday	30
Tuesday	20
Wednesday	25
Thursday	15
Friday	20

Complete the table and bar chart.

How many more children attend on Monday than on Friday?

10 because 30 - 20 = 10

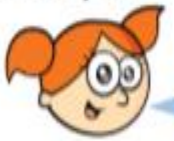

Alex says,

Less than 100 people go to breakfast club each week.

Do you agree? Explain your answer.

I disagree with Alex because 110 attend the club 110>100 so she is incorrect.

EXT 1:

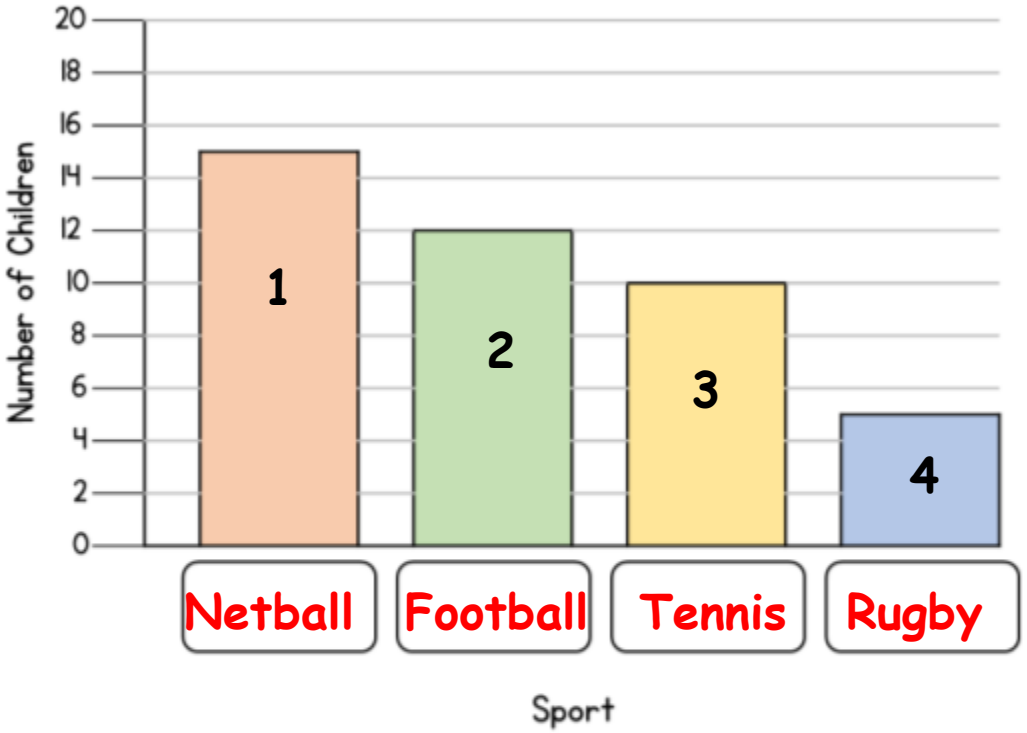

Use the information to complete the missing labels on the bar chart.

1 = Netball

2 = Football

3 = Tennis

4 = Rugby

Netball is the most popular sport.

Three times as many people like netball as like rugby.

Twice as many people like tennis as like rugby.

The number of people who like football is more than 10

EXT 2: Diagnostic Questions – Bar charts

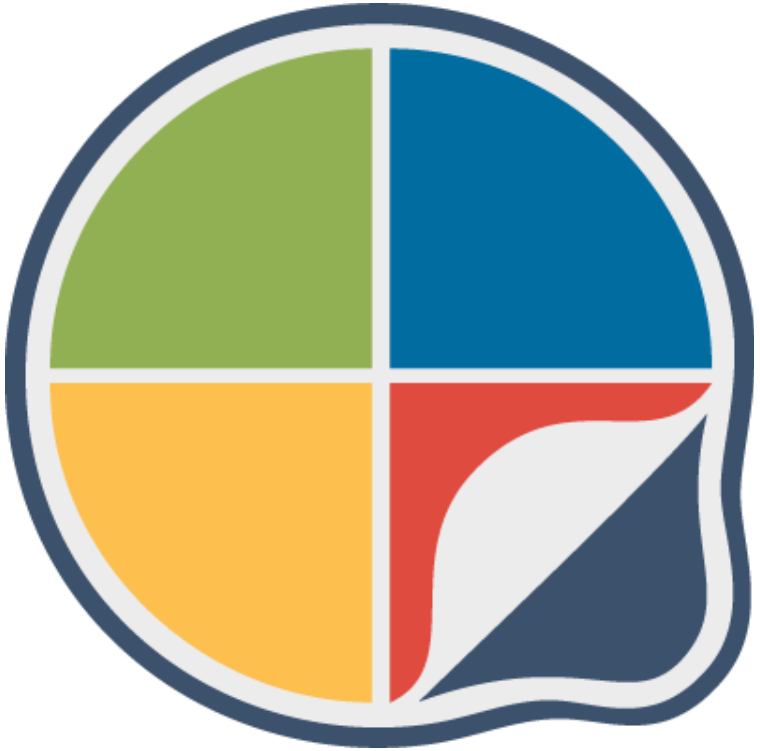